Combined Graduate Level Examination-2019 (Tier-I)

Roll Number	
Candidate Name	
Venue Name	
Exam Date	
Exam Time	
Subject	CGLE Tier I

LEARN WITH THE MOST PREDICTED QUESTIONS
CLICK HERE
www.myentrance.in

Section : General Intelligence and Reasoning

Q.1

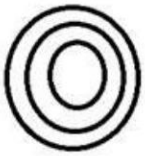

Which of the following sets is best represented by the given Venn diagram.

Ans
✗ 1. Truck, Ships, Transport
✗ 2. Paragraph, Sentence, Pen
✓ 3. Weeks, Years, Months
✗ 4. House, Window, Tenant

Question ID : 816161350
Status : Answered
Chosen Option : 3

Q.2

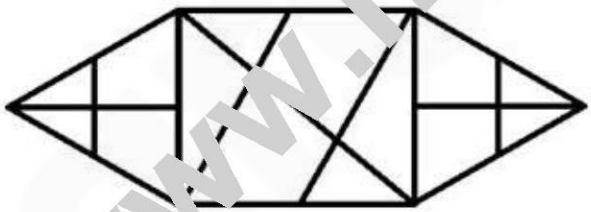

How many triangles are present in the given figure?

Ans
✗ 1. 19
✗ 2. 21
✗ 3. 23
✓ 4. 22

Question ID : 816161345
Status : Marked For Review
Chosen Option : 4

www.myentrance.in

Q.3 A group of three friends, K, L and M, are sitting in a café. Their average age is 24 years. Another friend 'N' joins the group and the new average age of the group becomes 23 years. If another friend 'R', whose age is 2 years more than that of 'N', replaces 'K', then the average age of L, M, N and R becomes 22.5 years. What is the age of K?

Ans
✔ 1. 24 years
✘ 2. 22 years
✘ 3. 20 years
✘ 4. 25 years

Question ID : 816161343
Status : Answered
Chosen Option : 1

Q.4

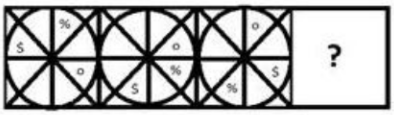

Select the figure that can replace the question mark (?) in the following series.

Ans
✘ 1. 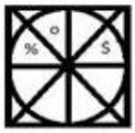
✔ 2. 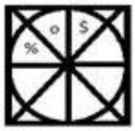
✘ 3. 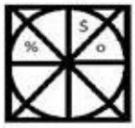
✘ 4. 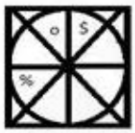

Question ID : 816161344
Status : Answered
Chosen Option : 2

www.myentrance.in

LEARN WITH THE MOST PREDICTED QUESTIONS
CLICK HERE
www.myentrance.in

Q.5 A + B means 'A is the father of B';

A – B means 'A is the sister of B';

A × B means 'A is the brother of B';

A ÷ B means 'A is the daughter of B'.

If, R + S × T – V ÷ U, then how is S related to U?

Ans
✔ 1. Son
✘ 2. Brother
✘ 3. Husband
✘ 4. Daughter

Question ID : 81616[illegible]35
Status : Answered
Chosen Opti[illegible] :

Q.6 Select the option that is related to the third word in the same way as the second word is related to the first word.

Crop : Farmer :: Food : ?

Ans
✔ 1. Chef
✘ 2. Vegetables
✘ 3. Utensil
✘ 4. Kitchen

Question ID : 816161330
Status : Marked For Review
Chosen Option : 1

Q.7 In a certain code language, BREATHER is coded as 29[illegible] How w[illegible] AVIATION be coded as in that language?

Ans
✘ 1. 14912956
✔ 2. 14912965
✘ 3. 12912954
✘ 4. 12910965

Question ID : 816161333
Status : Answered
Chosen Option : 2

Q.8 Four words have been given, out of which three are alike in some manner, while one is different. Select the odd word.

Ans
✔ 1. Brass
✘ 2. Iron
✘ 3. Silver
✘ 4. Copper

Question ID : 816161329
Status : Answered
Chosen Option : 1

www.myentrance.in

Q.9

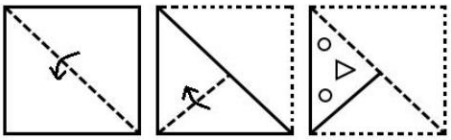

The sequence of folding a piece of paper and the manner in which the folded paper has been cut is shown in the following figures. How would this paper look when unfolded?

Ans

✗ 1.

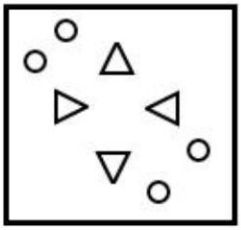

✗ 2.

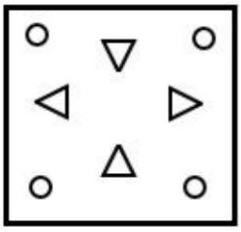

✓ 3.

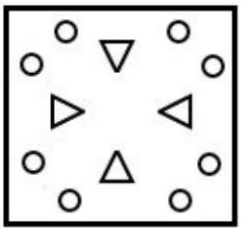

✗ 4.

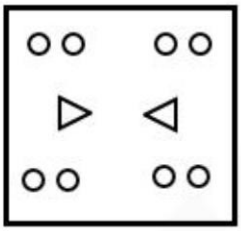

Question ID : 816161349
Status : Answered
Chosen Option : 3

Q.10 Select the option in which the numbers are related in the same way as are the numbers in the given set.
(343, 98, 21)

Ans

✗ 1. (1, 28, 288, 24)

✓ 2. (1331, 242, 33)

✗ 3. (217, 72, 18)

✗ 4. (512, 126, 27)

Question ID : 816161340
Status : Answered
Chosen Option : 2

www.myentrance.in

Q.11 Four number-pairs have been given, out of which three are alike in some manner and one is different. Select the number-pair that is different.

Ans

✗ 1. 14, 8

✗ 2. 56, 2

✓ 3. 28, 5

✗ 4. 16, 7

Question ID : 816161339
Status : Answered
Chosen Option : 4

Q.12

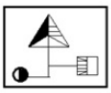

Which of the option figures is the exact mirror image of the given figure when the mirror is held at the right side?

Ans

✗ 1.

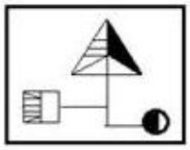

✗ 2.

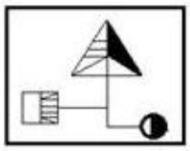

✗ 3.

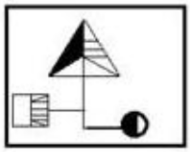

✓ 4.

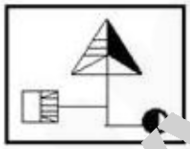

Question ID : 816161348
Status : Answered
Chosen Option : 4

www.myentrance.in

LEARN WITH THE MOST PREDICTED QUESTIONS
CLICK HERE
www.myentrance.in

Q.13 Read the given statements and conclusions carefully. Assuming that the information given in the statements is true, even if it appears to be at variance with commonly known facts, decide which of the given conclusions logically follow from the statements.

Statements:

1. All books are magazines.
2. Some books are novels.

Conclusions:

I. Some magazines are books.
II. No magazine is a book.
III. No novel is a magazine.
IV. Some novels are books.

Ans

✗ 1. Only conclusions II and III follow.

✗ 2. Only conclusions I and II follow.

✓ 3. Only conclusions I and IV follow.

✗ 4. Only conclusions I, II and IV follow.

Question ID : 816161336
Status : Answered
Chosen Option : 3

Q.14

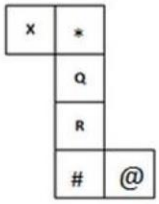

Select the cube that can be formed by folding the given sheet (unfolded box) along the lines.

Ans

✗ 1.
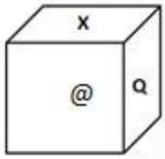

✗ 2.
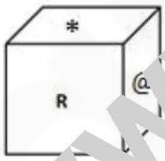

✗ 3.
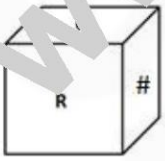

✓ 4.
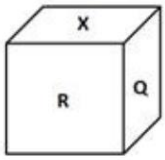

Question ID : 816161346
Status : Answered
Chosen Option : 4

www.myentrance.in

Q.15 Four letter-clusters have been given, out of which three are alike in some manner, while one is different. Select the odd letter-cluster.

Ans
1. VINE
2. SWJK
3. NOHA
4. LAIM

Question ID : 816161328
Status : Answered
Chosen Option : 2

Q.16 Study the given pattern carefully and select the number that can replace the question mark (?) in it.

10	4	7	5
15	7	8	25
14	3	6	12
10	?	14	65

Ans
1. 18
2. 16
3. 14
4. 10

Question ID : 816161341
Status : Not Answered
Chosen Option : --

Q.17 Select the number that can replace the question mark (?) in the following series.

11, 12, 36, 41, ?, 296

Ans
1. 287
2. 48
3. 123
4. 205

Question ID : 816161337
Status : Answered
Chosen Option : 1

Q.18 Select the combination of letters that when sequentially placed in the blanks of the given series will complete the series.

_uvwuv_wvtuw_uvwuv_wv_uw

Ans
1. t t u t v
2. t v w t t
3. t t t t t
4. t u t u t

Question ID : 816161331
Status : Answered
Chosen Option : 3

www.myentrance.in

Q.19 Select the letter-cluster that can replace the question mark (?) in the following series.

qDx, nHs, kLn, hPi, ?

Ans
1. EtD
2. eTd
3. fTe
4. eSd

Question ID : 816161326
Status : Answered
Chosen Option : 2

Q.20 If the following words are arranged as per their order in the English dictionary, which word will come fifth in the sequence?

1. Weekly
2. Weather
3. Weird
4. Weaver
5. Weight
6. Wielded

Ans
1. Weekly
2. Weird
3. Wielded
4. Weight

Question ID : 816161327
Status : Answered
Chosen Option : 2

Q.21 In a certain code language, 'VERBAL' is written as 'Q[illegible]VXK' [illegible] 'REACH' is written as 'MNXZF'. How will 'BRAVE' be written as in that language?

Ans
1. YMXQN
2. KMQXN
3. YNXQM
4. KQNM[illegible]

Question ID : 816161332
Status : Answered
Chosen Option : 1

LEARN WITH THE MOST PREDICTED QUESTIONS
CLICK HERE
www.myentrance.in

Q.22

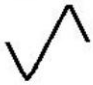

Select the option figure in which the given figure is embedded (rotation is NOT allowed).

Ans

✗ 1.

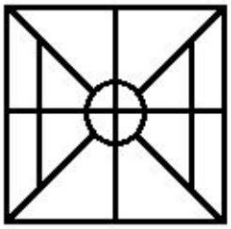

✗ 2.

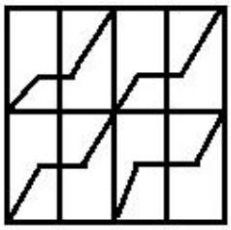

✓ 3.

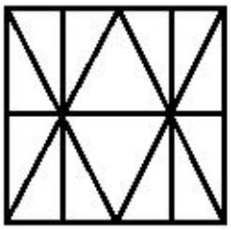

✗ 4.

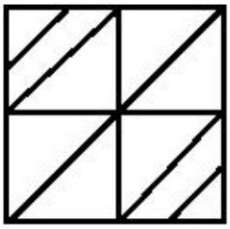

Question ID : 816161347
Status : Answered
Chosen Option : 3

Q.23 Select the option that is related to the third number in the same way as the second number is related to the first number and the sixth number is related to the fifth number.

78 : 117 :: 90 : ? :: 144 : ?

Ans

✗ 1. 12[illegible]

✗ 2. 1[illegible]

✗ 3. 144

✓ 4. 135

Question ID : 816161338
Status : Answered
Chosen Option : 4

www.myentrance.in

Q.24 Select the set of letters that when sequentially placed in the blanks of the given letter series will complete the series.

_m_ln_mlmnk_k_nl

Ans
✔ 1. k, n, k, l, m
✘ 2. k, l, k, l, m
✘ 3. m, n, k, l, m
✘ 4. l, n, k, l, n

Question ID : 816161334
Status : Answered
Chosen Option : 1

Q.25 The two given expressions on both the side of the '=' sign will have the same value if two numbers from either side or both side are interchanged. Select the correct numbers to be interchanged from the given options.

$4 + 6 \times 7 - 27 \div 3 = 7 \times 8 - 4 + 39 \div 3$

Ans
✘ 1. 3, 4
✔ 2. 6, 8
✘ 3. 8, 7
✘ 4. 6, 4

Question ID : 816161342
Status : Not Answered
Chosen Option : --

Section : General Awareness

Q.1 Which of the following is an east flowing river?

Ans
✘ 1. Sabarmati
✘ 2. Sharavati
✘ 3. Mahi
✔ 4. Brahmani

Question ID : 816161361
Status : Answered
Chosen Option : 2

Q.2 Under which of the following Amendments to the Constitution of India is defection to another party election made illegal?

Ans
✘ 1. 92nd
✘ 2. 61st
✔ 3. 52nd
✘ 4. 86th

Question ID : 816161369
Status : Not Answered
Chosen Option : --

www.myentrance.in

Q.3 The Battle of Chausa was fought between Humayun and _____.

Ans
1. Nadir Shah
2. Krishnadeva Raya
3. Sher Shah Suri
4. Hemu

Question ID : 816161363
Status : Answered
Chosen Option : 3

Q.4 How many degrees does the Earth rotate about its own axis in one hour?

Ans
1. 24
2. 15
3. 20
4. 10

Question ID : 816161357
Status : Answered
Chosen Option : 1

Q.5 The first electron shell which is the nearest to the nucleus never holds more than 'n' electrons, where 'n' is equal to:

Ans
1. 4
2. 8
3. 2
4. 6

Question ID : 816161359
Status : Answered
Chosen Option : 3

Q.6 In January 2020, with which country did India sign a MoU for content exchange programme between All India Radio and Betar?

Ans
1. Bhutan
2. Nepal
3. Bangladesh
4. Sri Lanka

Question ID : 816161374
Status : Answered
Chosen Option : 2

LEARN WITH THE MOST PREDICTED QUESTIONS
CLICK HERE
www.myentrance.in

Q.7 Which of the following monuments is NOT a part of the Qutub Complex?

Ans
1. Qutub Minar
2. Quwwat-ul-Islam Mosque
3. Alai Darwaza
4. Buland Darwaza

Question ID : 816161352
Status : Answered
Chosen Option : 2

Q.8 Who is the author of the book 'Hazaar Chaurasi Ki Maa'?

Ans
1. Rita Kothari
2. Sugathakumari
3. Mahasweta Devi
4. Krishna Sobti

Question ID : 816161367
Status : Answered
Chosen Option : 1

Q.9 The Act that transferred the power from the British East India Company to the British Crown in India was:

Ans
1. Government of India Act, 1947
2. Government of India Act, 1833
3. Government of India Act, 1835
4. Government of India Act, 1858

Question ID : 816161365
Status : Answered
Chosen Option : 4

Q.10 In the context of rivers and their tributaries, which of the following pairs is correct?

Ans
1. Alaknanda – Pindar
2. Indus – Subansiri
3. Godavari – Kosini
4. Krishna – Manjra

Question ID : 816161362
Status : Not Answered
Chosen Option : --

www.myentrance.in

Q.11 Which of the following pairs is associated with the taxation system of the Marathas?

Ans
1. Zat and Sawar
2. Chauth and Sardeshmukhi
3. Polaj and Parauti
4. Iqta and Jagir

Question ID : 816161364
Status : Answered
Chosen Option : 2

Q.12 Which of the following is a heritage site of Madhya Pradesh?

Ans
1. Hampi
2. Sasaram
3. Bhimbetka
4. Lepakshi

Question ID : 816161351
Status : Answered
Chosen Option : 3

Q.13 Which of the following states does NOT share its boundary with Bhutan

Ans
1. Sikkim
2. Arunachal Pradesh
3. West Bengal
4. Meghalaya

Question ID : 816161360
Status : Answered
Chosen Option : 4

Q.14 Under which Article can the Parliament amend the Constitution?

Ans
1. Article 374
2. Article 368
3. Article 74
4. Article 369

Question ID : 816161370
Status : Answered
Chosen Option : 2

www.myentrance.in

Q.15 Which among the following is the food tube?

Ans
1. Thymus
2. Larynx
3. Oesophagus
4. Aorta

Question ID : 816161356
Status : Answered
Chosen Option : 3

Q.16 In which year was NABARD established?

Ans
1. 1979
2. 1982
3. 1981
4. 1978

Question ID : 816161353
Status : Marked For Review
Chosen Option : 1

Q.17 Which ISO certification pertains to Environmental Management System?

Ans
1. 9001
2. 14001
3. 22000
4. 27001

Question ID : 816161354
Status : Not Answered
Chosen Option : --

Q.18 In July 2019, which among the following operations was launched by the BSF to fortify the Pakistan border in Punjab and Jammu?

Ans
1. Vayuputra
2. Chakravyuh
3. Sudarshan
4. Garuda

Question ID : 816161375
Status : Answered
Chosen Option : 4

LEARN WITH THE MOST PREDICTED QUESTIONS
CLICK HERE
www.myentrance.in

Q.19 Which of the following statements is correct with reference to the Karachi Session of the Congress (1931)?

Ans
✔ 1. The Gandhi-Irwin Pact was ratified
✘ 2. Mahatma Gandhi presided over the session
✘ 3. The Khilafat movement was launched at this event
✘ 4. The Quit-India Resolution was passed

Question ID : 816161366
Status : Answered
Chosen Option : 1

Q.20 With which sport is Archana Kamath associated?

Ans
✘ 1. Badminton
✘ 2. Lawn Tennis
✔ 3. Table Tennis
✘ 4. Squash

Question ID : 816161372
Status : Answered
Chosen Option : 2

Q.21 Which country hosted the 13th South Asian Games?

Ans
✘ 1. Maldives
✔ 2. Nepal
✘ 3. India
✘ 4. Bhutan

Question ID : 816161373
Status : Answered
Chosen Option : 2

Q.22 The Arid Forest Research Institute is located in _____.

Ans
✘ 1. Jaipur
✔ 2. Jodhpur
✘ 3. Dehradun
✘ 4. Ahmedabad

Question ID : 816161358
Status : Not Answered
Chosen Option : --

www.myentrance.in

Q.23 Ozone at the higher level of the atmosphere is a product of _____ acting on oxygen molecules.

Ans
1. gamma rays
2. x-rays
3. UV radiation
4. IR radiation

Question ID : 816161355
Status : Answered
Chosen Option : 3

Q.24 The SASTRA - Ramanujan Prize is awarded in the field of:

Ans
1. Mathematics
2. Dance
3. Literature
4. Chemistry

Question ID : 816161368
Status : Answered
Chosen Option : 1

Q.25 Which female Indian cricketer won the BCCI C.K. Nayudu Lifetime Achievement Award for 2019?

Ans
1. Shantha Rangaswamy
2. Anjum Chopra
3. Jhulan Goswami
4. Diana Edulji

Question ID : 816161371
Status : Answered
Chosen Option : 2

Section : Quantitative Aptitude

Q.1 Amit borrowed a sum of ₹25,000 on simple interest. Bhola borrowed the same amount on compound interest (interest compounded yearly). At the end of 2 years, Bhola had to pay ₹160 more interest than Amit. The rate of interest charged per annum is:

Ans
1. $\frac{16}{25}\%$
2. 8%
3. $\frac{8}{25}\%$
4. $3\frac{1}{8}\%$

Question ID : 816161383
Status : Not Answered
Chosen Option : --

www.myentrance.in

Q.2 The lengths of the diagonals of a rhombus are 16 cm and 12 cm. Its area is:

Ans
✗ 1. 69 cm^2
✗ 2. 28 cm^2
✗ 3. 48 cm^2
✓ 4. 96 cm^2

Question ID : 816161386
Status : Answered
Chosen Option : 4

Q.3 The coefficient of x in $(x-3y)^3$ is:

Ans
✗ 1. $-3y^2$
✗ 2. $-27y^2$
✓ 3. $27y^2$
✗ 4. $3y^2$

Question ID : 816161388
Status : Not Answered
Chosen Option : --

Q.4 If $a+\frac{1}{a}=5$ then $a^3+\frac{1}{a^3}$ is:

Ans
✗ 1. 80
✓ 2. 110
✗ 3. 10
✗ 4. 140

Question ID : 816161389
Status : Answered
Chosen Option : 2

Q.5 The largest number which should replace * in the number 2365*4 to make the number divisible by 4 is:

Ans
✓ 1. 8
✗ 2.
✗ 3. 9
✗ 4. 2

Question ID : 816161376
Status : Answered
Chosen Option : 1

www.myentrance.in

Q.6 Two cyclists X and Y start at the same time from place A and go towards place B at a speed of 6 km/h and 8 km/h, respectively. Despite stopping for 15 minutes during the journey, Y reaches 10 minutes earlier than X. The distance between the places A and B is:

Ans
1. 6 km
2. 8 km
3. 16.5 km
4. 10 km

Question ID : 816161385
Status : Not Answered
Chosen Option : --

Q.7 Amit and Sunil together can complete a work in 9 days, Sunil and Dinesh together can complete the same work in 12 days, and Amit and Dinesh together can complete the same work in 18 days. In how many days will they complete the work if Amit, Sunil and Dinesh work together?

Ans
1. 16 days
2. 12 days
3. 14 days
4. 8 days

Question ID : 816161384
Status : Answered
Chosen Option : 4

Q.8 The following table shows the income (in ₹) for a particular month, together with their source, in respect of 5 employees (A, B, C, D and E).

	A	B	C	D	E
Salary	52,000	48,500	42,000	31,000	25,000
Overtime	0	0	1,500	2,500	3,200
Arrears	5,500	4,500	4,000	3,000	1,500
Bonus	3,500	3,000	2,500	2,000	2,[illegible]00
Miscellaneous income	5,000	3,000	2,000	1,500	[illegible]
Total	66,000	59,000	52,000	4[illegible]00	3[illegible]00

How many employees got more than a total of [illegible]0,000 as income other than salary?

Ans
1. 4
2. 3
3. 1
4. [illegible]

Question ID : 816161400
Status : Answered
Chosen Option : 4

LEARN WITH THE MOST PREDICTED QUESTIONS
CLICK HERE
www.myentrance.in

Q.9 The following table shows the daily earnings of 45 skilled workers.

Earnings (in ₹)	700 to 800	800 to 900	900 to 1,000	1,000 to 1,100	1,100 to 1,200	1,200 to 1,300
Number of workers	4	15	10	10	4	2

How many workers earn less than ₹1,100 in a day?

Ans
✗ 1. 10
✗ 2. 29
✓ 3. 39
✗ 4. 43

Question ID : 816161397
Status : Answered
Chosen Option : 3

Q.10

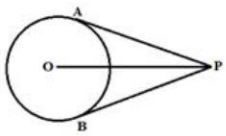

In the given figure, if $\angle APO = 35°$, then which of the following options is correct?

Ans
✗ 1. $\angle BPO = 55°$
✗ 2. $\angle APB = 80°$
✓ 3. $\angle BPO = 35°$
✗ 4. $\angle APB = 60°$

Question ID : 816161390
Status : Answered
Chosen Option : 3

Q.11 The number of students enrolled in different streams in a college is shown in the following table.

Science		Arts		Commerce		Vocational	
Girls	Boys	Girls	Boys	Girls	Boys	Girls	Boys
35	18	[illegible]	47	45	40	10	30

The ratio of total number of boys to that of girls in the college is:

Ans
✓ 1. 27 : 23
✗ 2. 13 : 12
✗ 3. 1 : 1
✗ 4. 23 : 27

Question ID : 816161399
Status : Answered
Chosen Option : 1

www.myentrance.in

Q.12 Solve the following

$113 \times 87 = ?$

Ans
✔ 1. 9831
✘ 2. 10169
✘ 3. 10000
✘ 4. 10026

Question ID : 816161387
Status : Answered
Chosen Option : 1

Q.13 In a school, 4 % of the students did not appear for the annual exams. 10% of the students who appeared for the exams could not pass the exam. Out of the remaining students, 50% got distinction marks and 432 students passed the exam but could not get distinction marks. The total number of students in the school is:

Ans
✘ 1. 878
✘ 2. 1000
✔ 3. 1200
✘ 4. 960

Question ID : 816161380
Status : Answered
Chosen Option : 2

Q.14 A shopkeeper marked a computer table for ₹7,200. He allows a discount of 10% on [illegible] and yet makes profit of 8%. What will be his gain percentage if he does NOT allow any discount?

Ans
✘ 1. 18%
✘ 2. 2%
✘ 3. 9%
✔ 4. 20%

Question ID : 816161379
Status : Answered
Chosen Option : 4

Q.15 Solve the following.

$\frac{4}{3} \div \frac{1}{6} \times [illegible] 1 = ?$

Ans
✔ 1. 15
✘ 2. 3
✘ 3. 8
✘ 4. −2

Question ID : 816161377
Status : Answered
Chosen Option : 1

www.myentrance.in

Q.16 In a wallet, there are notes of the denominations ₹10 and ₹50. The total number of notes is 12. The number of ₹10 and ₹50 notes are in the ratio of 1 : 2. Total money in the wallet is:

Ans
✗ 1. ₹360
✗ 2. ₹280
✗ 3. ₹110
✓ 4. ₹440

Question ID : 816161382
Status : Answered
Chosen Option : 4

Q.17

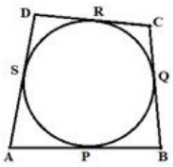

In the given figure, if AB = 10 cm, CD = 7 cm, SD = 4 cm and AS = 5 cm, then BC = ?

Ans
✗ 1. 9 cm
✗ 2. 7.5 cm
✗ 3. 6 cm
✓ 4. 8 cm

Question ID : 816161391
Status : Answered
Chosen Option : 4

Q.18 During a medical check-up, the heights of 40 students in a class were recorded as shown in the following table.

Height (in cm)	less than 175	less than 170	less than 165	less than 160	less than 155	less than [illegible]
Number of students	40	35	25	16	8	4

How many students have a height of 165 cm or more?

Ans
✓ 1. 15
✗ 2. 10
✗ 3. 16
✗ 4. 2[illegible]

Question ID : 816161398
Status : Not Answered
Chosen Option : --

LEARN WITH THE MOST PREDICTED QUESTIONS
CLICK HERE
www.myentrance.in

Q.19 The value of $\frac{sin30°sin60°}{cos60°cos30°} - tan45°$ is:

Ans
1. 2 ✗
2. 0 ✓
3. $\frac{2-\sqrt{2}}{2}$ ✗
4. 5 ✗

Question ID : 816161395
Status : Answered
Chosen Option : 2

Q.20 24 students collected money for donation. The average contribution was ₹50. Later on, their teacher also contributed some money. Now the average contribution is ₹56. The teacher's contribution is:

Ans
1. ₹200 ✓
2. ₹106 ✗
3. ₹56 ✗
4. ₹194 ✗

Question ID : 816161378
Status : Answered
Chosen Option : 1

Q.21

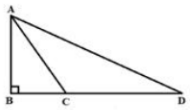

In the given figure, if AB = 8 cm, AC = 10 cm, $\angle ABD = 90°$ and AD = [illegible] cm, the measure of CD is:

Ans
1. 10 cm ✗
2. 9 cm ✓
3. 11 cm ✗
4. 8 cm ✗

Question ID : 816161393
Status : Answered
Chosen Option : 2

Q.22 In a triangle, if the measures of two sides are 5 cm and 8 cm, then the third side can be:

Ans
1. 2 cm ✗
2. 14 cm ✗
3. 3 cm ✗
4. 4 cm ✓

Question ID : 816161392
Status : Answered
Chosen Option : 4

www.myentrance.in

Q.23 A manufacturer sells cooking gas stoves to shopkeepers at 10% profit, and in turn they sell the cooking gas stoves to customer to earn 15% profit. If a customer gets a cooking gas stove for ₹7,590, then what is its manufacturing cost?

Ans
✗ 1. ₹5,000
✗ 2. ₹5,090
✓ 3. ₹6,000
✗ 4. ₹6,500

Question ID : 816161381
Status : Answered
Chosen Option : 3

Q.24 If $(cos^2\theta - 1)(1 + tan^2\theta) + 2tan^2\theta = 1, 0° \leq \theta \leq 90°$ then θ is:

Ans
✗ 1. $60°$
✓ 2. $45°$
✗ 3. $90°$
✗ 4. $30°$

Question ID : 816161394
Status : Answered
Chosen Option : 4

Q.25 Solve the following. $sin0°sin30°sin45°sin60°sin90° = ?$

Ans
✗ 1. 4
✗ 2. $\frac{\sqrt{6}}{8}$
✗ 3. 1
✓ 4. 0

Question ID : 816161396
Status : Answered
Chosen Option : 4

Section : English Comprehension

Q.1 Select the most appropriate meaning of the given idiom.

Pull a fast one

Ans
✓ 1. Trick someone
✗ 2. Progress fast
✗ 3. Take quick action
✗ 4. Believe someone easily

Question ID : 816161420
Status : Marked For Review
Chosen Option : 3

www.myentrance.in

Q.2 Select the most appropriate option to fill in the blank.

The poor man was _____ entry to the restaurant.

Ans
1. derived
2. denied
3. devoid
4. deluded

Question ID : 816161426
Status : Answered
Chosen Option : 2

Q.3 Select the correct passive form of the given sentence.

A child could understand his theory.

Ans
1. His theory was understood by a child.
2. His theory could be understood by a child.
3. His theory can be understood by a child.
4. His theory is being understood by a child.

Question ID : 816161403
Status : Answered
Chosen Option : 2

Q.4 Given below are four jumbled sentences. Out of the given options, pick the one that gives their correct order.

A. These lotteries organised by State Governments seem harmless.
B. Lured by this, millions of poor people waste their hard earned money.
C. Crores of rupees and gold are offered as prizes.
D. People buy lotteries hoping to become rich overnight.

Ans
1. DACB
2. DBCA
3. CABD
4. CBAD

Question ID : 816161414
Status : Answered
Chosen Option : 1

Q.5 Select the most appropriate antonym of the given word.

FICKLE

Ans
1. Crafty
2. Flighty
3. Subtle
4. Stable

Question ID : 816161418
Status : Answered
Chosen Option : 4

www.myentrance.in

Q.6 In the sentence identify the segment which contains the grammatical error.

We had a long discussion at a cup of coffee.

Ans
1. of coffee
2. at a cup
3. We had
4. a long discussion

Question ID : 816161402
Status : Answered
Chosen Option : 2

Comprehension:

In the following passage some words have been deleted. Fill in the blanks with the help of the alternatives given. Select the most appropriate option for each blank.

Agra's marble-marvel has such an overwhelming presence (1)_____ other monuments in the town have been relegated (2) _____ oblivion. Amongst such 60 odd monuments in (3) _____ town, the Red Taj is the most (4) _____ and relatively well-preserved. The tomb in red sandstone was (5) _____ by Ann Hessing, widow of a Dutch officer, after his death in 1803.

SubQuestion No : 7

Q.7 Select the correct option to fill in blank 1.

Ans
1. that
2. but
3. than
4. If

Question ID : 816161408
Status : Answered
Chosen Option : 1

Comprehension:

In the following passage some words have been deleted. Fill in the blanks with the help of the alternatives given. Select the most appropriate option for each blank.

Agra's marble-marvel has such an overwhelming presence (1)_____ other monuments in the town have been relegated (2) _____ oblivion. Amongst such 60 odd monuments in (3) _____ town, the Red Taj is the most (4) _____ and relatively well-preserved. The tomb in red sandstone was (5) _____ by Ann Hessing, widow of a Dutch officer, after his death in 1803.

SubQuestion No : 8

Q.8 Select the correct option to fill in blank 2.

Ans
1. with
2. to
3. on
4. by

Question ID : 816161409
Status : Marked For Review
Chosen Option : 4

www.myentrance.in

Comprehension:

In the following passage some words have been deleted. Fill in the blanks with the help of the alternatives given. Select the most appropriate option for each blank.

Agra's marble-marvel has such an overwhelming presence (1)_____ other monuments in the town have been relegated (2) _____ oblivion. Amongst such 60 odd monuments in (3) _____ town, the Red Taj is the most (4) _____ and relatively well-preserved. The tomb in red sandstone was (5) _____ by Ann Hessing, widow of a Dutch officer, after his death in 1803.

SubQuestion No : 9

Q.9 Select the correct option to fill in blank 3.

Ans
✔ 1. the
✘ 2. a
✘ 3. an
✘ 4. their

Question ID : 816161410
Status : Answered
Chosen Option : [illegible]

Comprehension:

In the following passage some words have been deleted. Fill in the blanks with the help of the alternatives given. Select the most appropriate option for each blank.

Agra's marble-marvel has such an overwhelming presence (1)_____ other monuments in the town have been relegated (2) _____ oblivion. Amongst such 60 odd monuments in (3) _____ town, the Red Taj is the most (4) _____ and relatively well-preserved. The tomb in red sandstone was (5) _____ by Ann Hessing, widow of a Dutch officer, after his death in 1803.

SubQuestion No : 10

Q.10 Select the correct option to fill in blank 4.

Ans
✔ 1. elegant
✘ 2. adequate
✘ 3. active
✘ 4. efficient

Question ID : 816161411
Status : Answered
Chosen Option : 1

www.myentrance.in

LEARN WITH THE MOST PREDICTED QUESTIONS
CLICK HERE
www.myentrance.in

Comprehension:

In the following passage some words have been deleted. Fill in the blanks with the help of the alternatives given. Select the most appropriate option for each blank.

Agra's marble-marvel has such an overwhelming presence (1)_____ other monuments in the town have been relegated (2) _____ oblivion. Amongst such 60 odd monuments in (3) _____ town, the Red Taj is the most (4) _____ and relatively well-preserved. The tomb in red sandstone was (5) _____ by Ann Hessing, widow of a Dutch officer, after his death in 1803.

SubQuestion No : 11

Q.11 Select the correct option to fill in blank 5.

Ans
1. building
2. to build
3. built
4. build

Question ID : 816161412
Status : Answered
Chosen Option : 3

Q.12 In the sentence identify the segment which contains the grammatical error.

The both children go to the same school.

Ans
1. The both
2. children go
3. to the
4. same school

Question ID : 816161401
Status : Not Answered
Chosen Option : --

Q.13 Select the most appropriate synonym of the given word.

CORDIAL

Ans
1. rude
2. cold
3. hard
4. warm

Question ID : 816161415
Status : Marked For Review
Chosen Option : 4

www.myentrance.in

Q.14 Select the most appropriate synonym of the given word.

DISHEARTENED

Ans
✔ 1. depressed
✘ 2. disgusted
✘ 3. disgraced
✘ 4. disliked

Question ID : 816161416
Status : Marked For Review
Chosen Option : 1

Q.15 Select the correct indirect form of the given sentence.

Mahesh said to Rita, "Don't play in the sun."

Ans
✔ 1. Mahesh advised Rita not to play in the sun.
✘ 2. Mahesh told to Rita to not play in the sun.
✘ 3. Mahesh requested Rita that don't play in the sun.
✘ 4. Mahesh ordered Rita that not play in the sun.

Question ID : 816161404
Status : Answered
Chosen Option : 1

Q.16 Select the most appropriate option to substitute the underlined segment in the given sentence. If there is no need to substitute it, select No improvement.

If they will get married , they will probably settle in Mumbai

Ans
✘ 1. If they will be getting married
✔ 2. If they get married
✘ 3. If they had got married
✘ 4. No improvement

Question ID : 816161406
Status : Answered
Chosen Option : 2

Q.17 Select the most appropriate option to substitute the underlined segment in the given sentence. If there is no need to substitute it, select No improvement.

They stopped to laugh as soon as the teacher entered the classroom.

Ans
✘ 1. stop laughing
✔ 2. stopped laughing
✘ 3. No improvement
✘ 4. stopped laugh

Question ID : 816161405
Status : Answered
Chosen Option : 2

www.myentrance.in

Q.18 Select the most appropriate one word substitution for the given group of words.

Pertaining to an individual from birth

Ans
✔ 1. Congenital
✘ 2. Habitual
✘ 3. Chronic
✘ 4. Anomaly

Question ID : 816161422
Status : Marked For Review
Chosen Option : 3

Q.19 Select the INCORRECTLY spelt word.

Ans
✘ 1. Monarch
✘ 2. Rebel
✔ 3. Delegait
✘ 4. Edible

Question ID : 816161423
Status : Answered
Chosen Option : 3

Q.20 Select the INCORRECTLY spelt word.

Ans
✘ 1. Opportunity
✔ 2. Omision
✘ 3. Obscure
✘ 4. Obsolete

Question ID : 816161424
Status : Answered
Chosen Option : 2

Q.21 Given below are four jumbled sentences. Out of the given options pick the one that gives their correct order.

A. These are generated by a violent undersea disturbance or ocean activity.
B. Once generated, they travel outward on the ocean surface in all directions.
C. A tsunami is made up of a series of very long waves.
D. Spreading this, they look like ripples caused by throwing a rock in a pond.

Ans
✘ 1. BDCA
✘ 2. BADC
✔ 3. CABD
✘ 4. CBDA

Question ID : 816161413
Status : Answered
Chosen Option : 3

www.myentrance.in

Q.22 Select the most appropriate meaning of the given idiom.

See eye to eye

Ans
1. Be suspicious
2. Agree with someone
3. Stare at someone
4. See clearly

Question ID : 816161419
Status : Not Answered
Chosen Option : --

Q.23 Select the most appropriate option to fill in the blank.

Have you _____ for a job in this company?

Ans
1. approved
2. applied
3. supplied
4. appointed

Question ID : 816161425
Status : Answered
Chosen Option : 2

Q.24 Select the most appropriate antonym of the given word.

HASTE

Ans
1. Lose
2. Rush
3. Dash
4. Delay

Question ID : 816161417
Status : Answered
Chosen Option : 4

Q.25 Select the most appropriate one word substitution for the given group of words.

To increase the speed

Ans
1. Accelerate
2. Activate
3. Exhilarate
4. Assimilate

LEARN WITH THE MOST PREDICTED QUESTIONS
CLICK HERE
www.myentrance.in

Question ID : 816161421
Status : Answered
Chosen Option : 1

www.myentrance.in